Step Graphs (A.K.A. GIF)

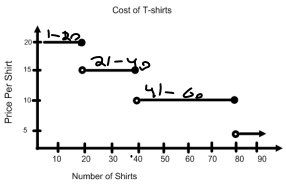

What can we read from this graph?

Jan 9-8:14 PM

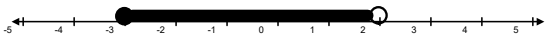

Remember inequalities and number lines....

In this case I'm talking about a number between -3 (inclusively) to 2 (excluding the 2 as a possibility).

● = *the number is included*

○ = *the number is excluded*

This can also be represented as an interval [-3, 2[

[-3, 2[

Jan 9-8:25 PM

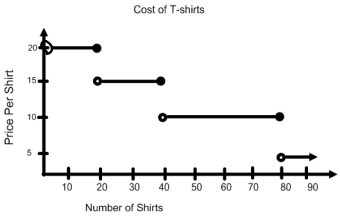

So....

Jan 9-8:35 PM

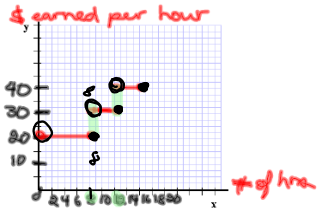

A technician earns 20$ per hour for an eight-hour workday.

When he works overtime, he earns 30$ per hour for each extra hour worked up to 12 hours.

After 12 hours, he is paid 40$ per hour. He cannot work more than 16 hours in one day.

Critical Values:

Independent variables for which we observe a jump or an abrupt change

Ex: The critical values are 8 and 12.

Jan 9-8:46 PM

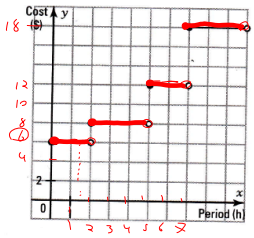

What is the cost for a period of

1. 1 h 30? 6
2. 4 hours? 8
3. 6 hours? 12
4. 8 hours? 16

If the cost is $8, in what interval lies the length x of the period? _____

Jan 9-8:51 PM

y = ?

3 6

$3 \leq x < 6$

≤ = including = ●

< = Not including = ○

Jan 30-2:06 PM

Feb 15-12:37 PM